APRENDENDO A CONTAR COM CHICO BENTO

NOME:

DATA:_____/_____/2020

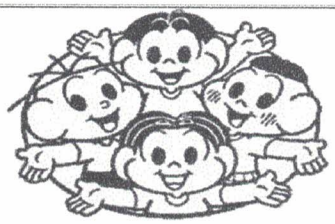

1

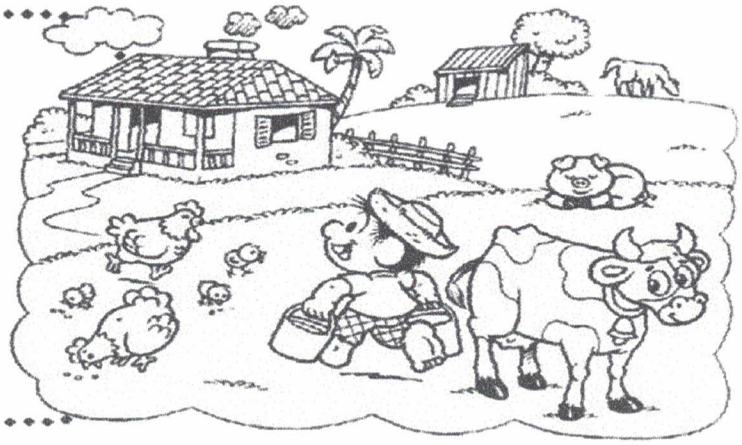

A FAMÍLIA DE CHICO BENTO MORA EM **UM** SÍTIO.

PINTE OS QUADRINHOS QUE TÊM O NÚMERO 1 ESCRITO CORRETAMENTE:

1	↑	1	1	1	1	↑	1	1

VAMOS TREINAR!

1	1	1	1	1	1	1	1	1
1								

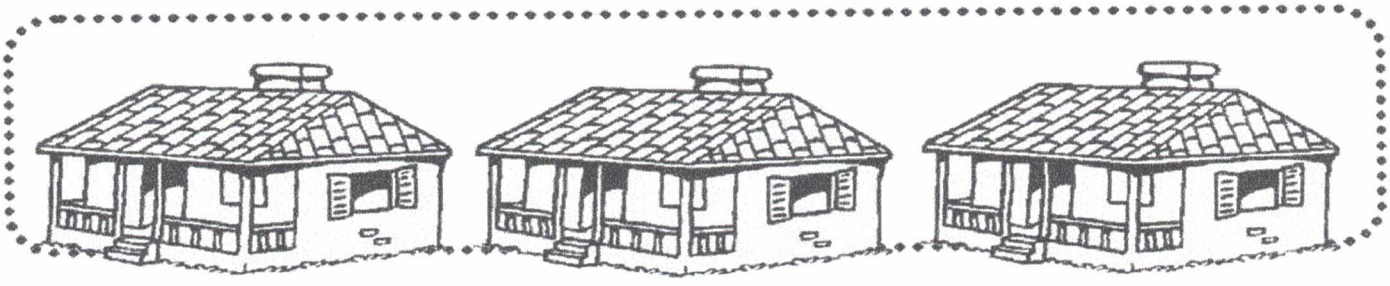

PINTE 1 CASINHA.

NOME:

DATA:_____/_____/2020

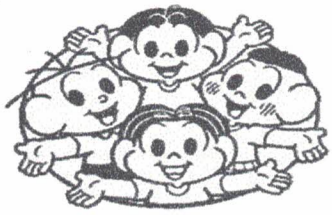

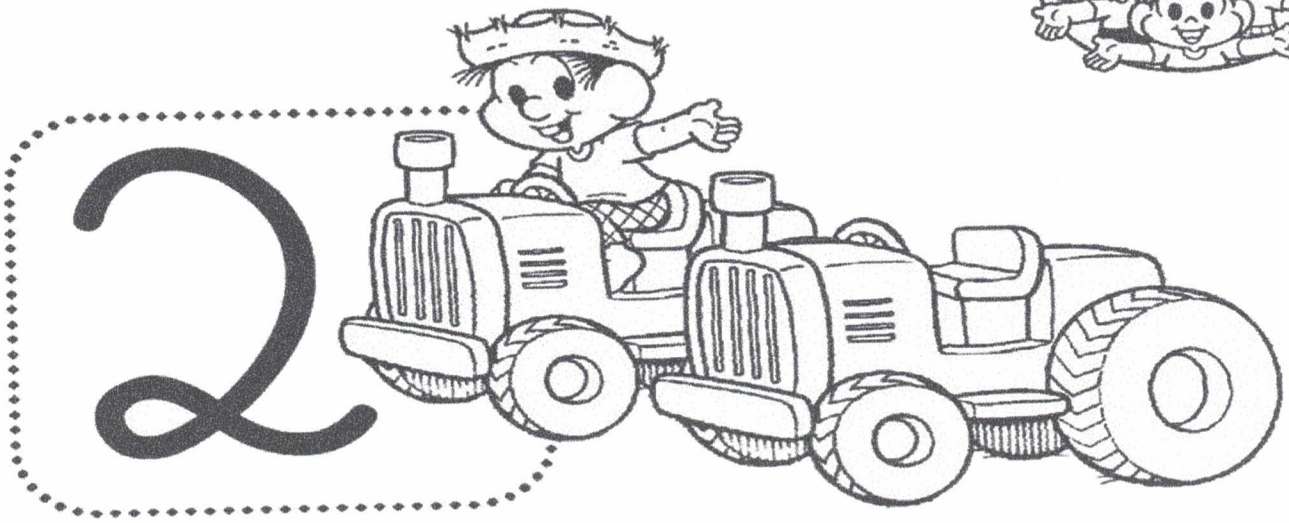

ELES TÊM **DOIS** TRATORES.

PINTE OS QUADRINHOS QUE TÊM O NÚMERO 2 ESCRITO CORRETAMENTE:

2	2	2	2	2	2	2	2	2

VAMOS TREINAR!

2	2	2	2	2	2	2	2	2

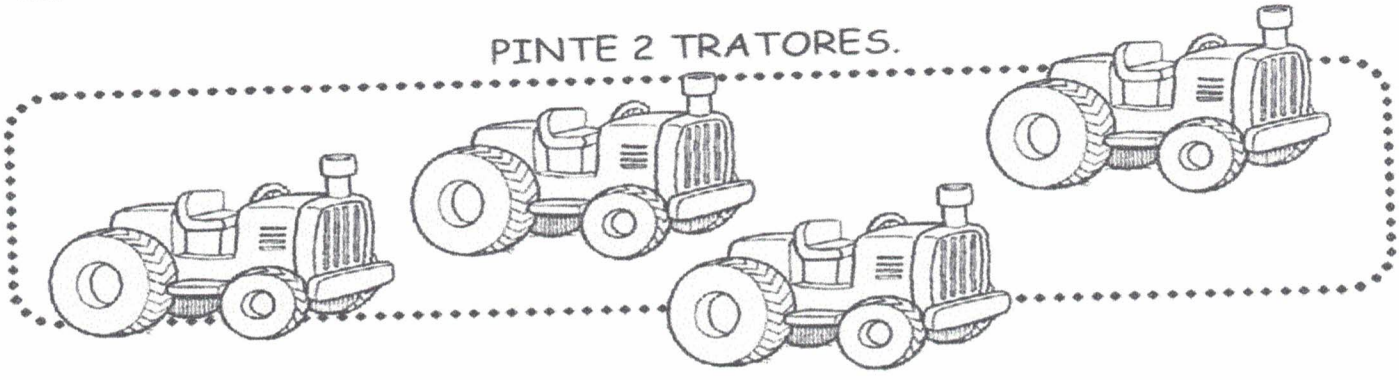

PINTE 2 TRATORES.

NOME:

DATA:_____/_____/2020

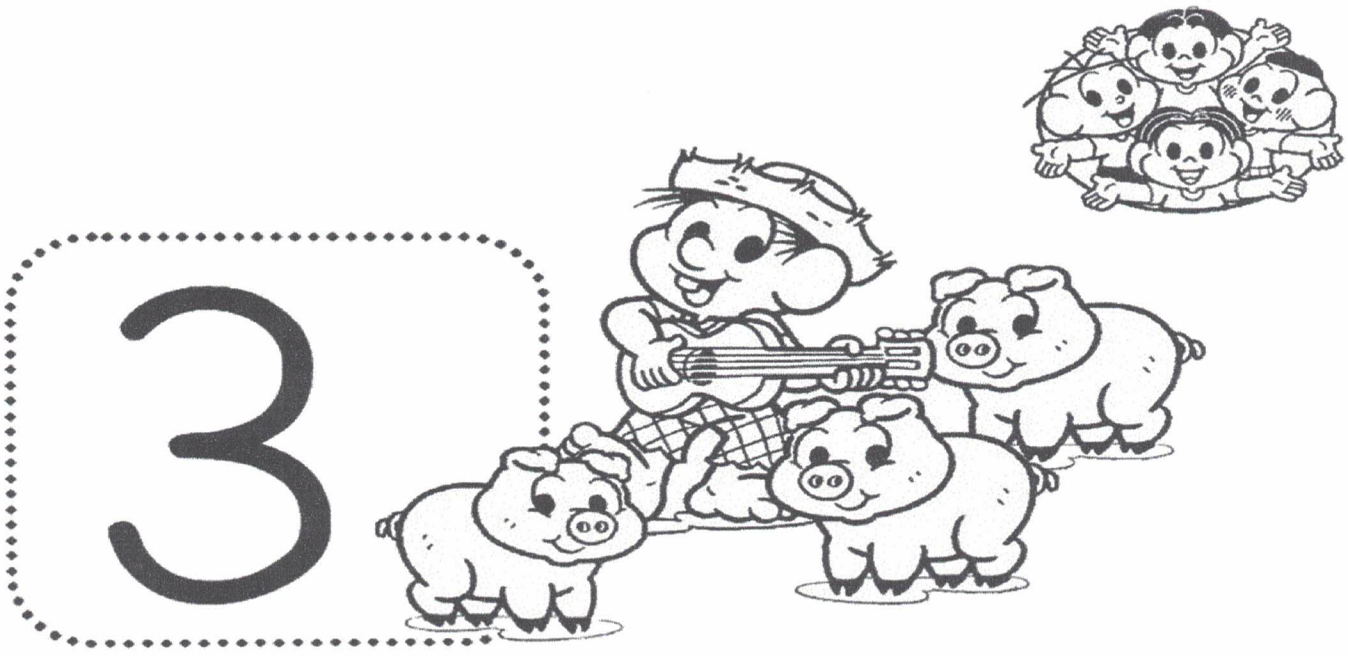

NO SÍTIO DE CHICO TEM **TRÊS** PORQUINHOS.

PINTE OS QUADRINHOS QUE TÊM O NÚMERO **3** ESCRITO CORRETAMENTE:

3	3	Ɛ	3	3	3	3	Ɛ	3

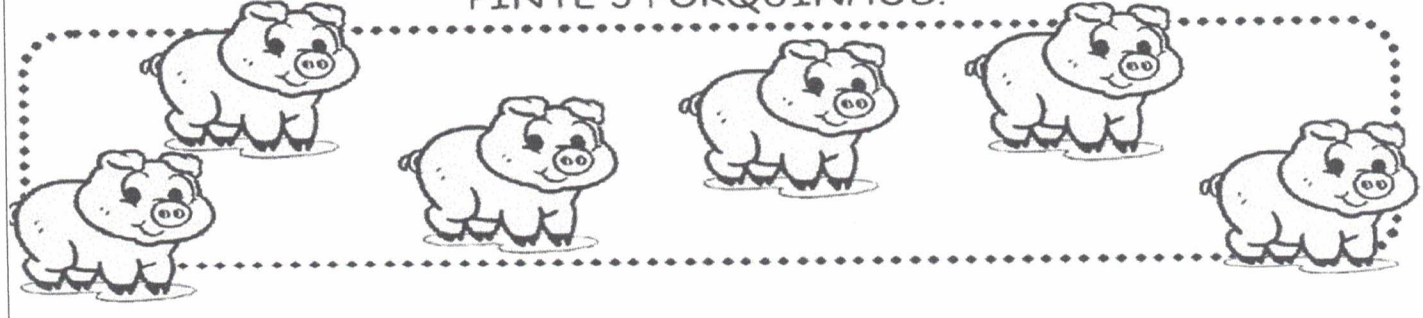

VAMOS TREINAR!

3	3	3	3	3	3	3	3	3
3								

PINTE 3 PORQUINHOS.

NOME:

DATA:_____/_____/2020

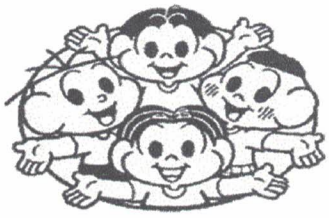

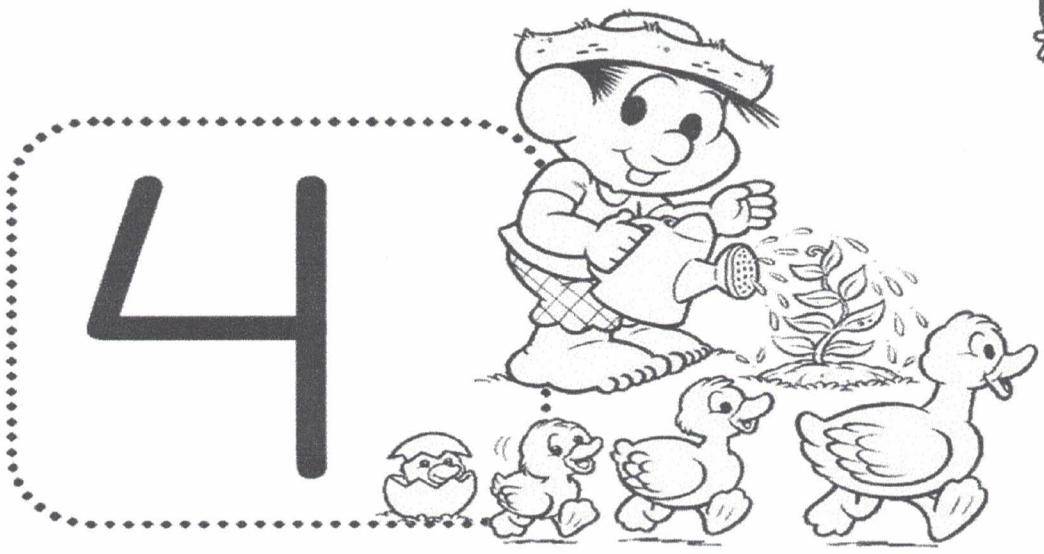

NA LAGOA VIVEM **QUATRO** PATOS.

PINTE OS QUADRINHOS QUE TÊM O NÚMERO **4** ESCRITO CORRETAMENTE:

4	4	4	4	4	4	4	4	4

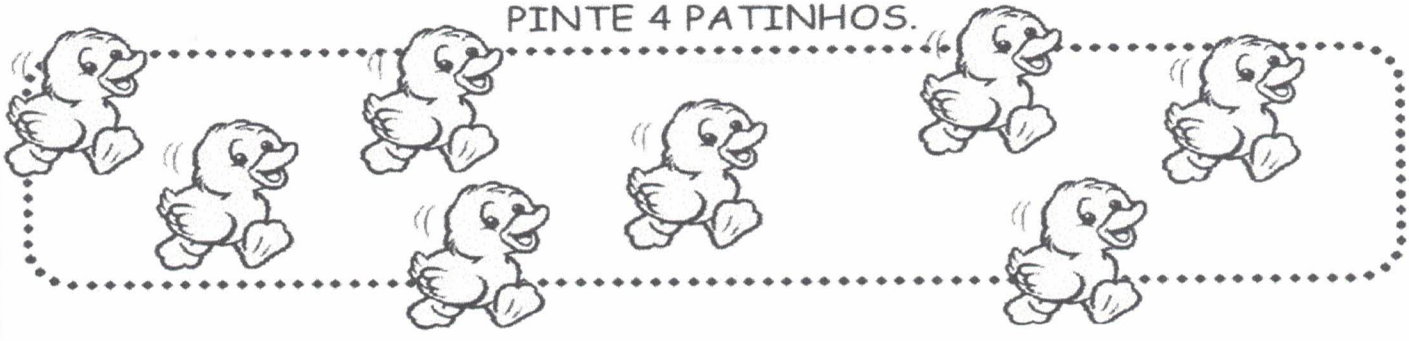

VAMOS TREINAR!

4	4	4	4	4	4	4	4	4
4								

PINTE 4 PATINHOS.

NOME:

DATA:_____/_____/2020

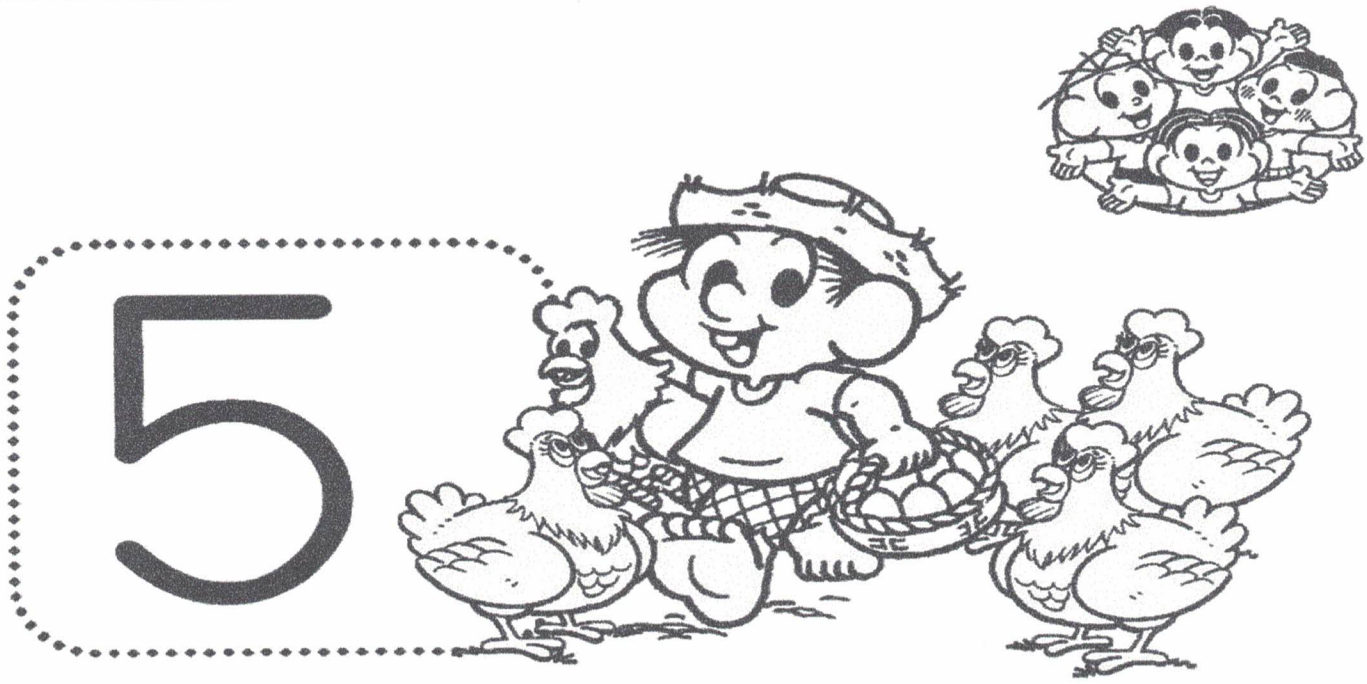

TÊM **CINCO** GALINHAS QUE PÕEM MUITOS OVOS.

PINTE OS QUADRINHOS QUE TÊM O NÚMERO **5** ESCRITO CORRETAMENTE:

5	5	2	5	5	2	5	5	5

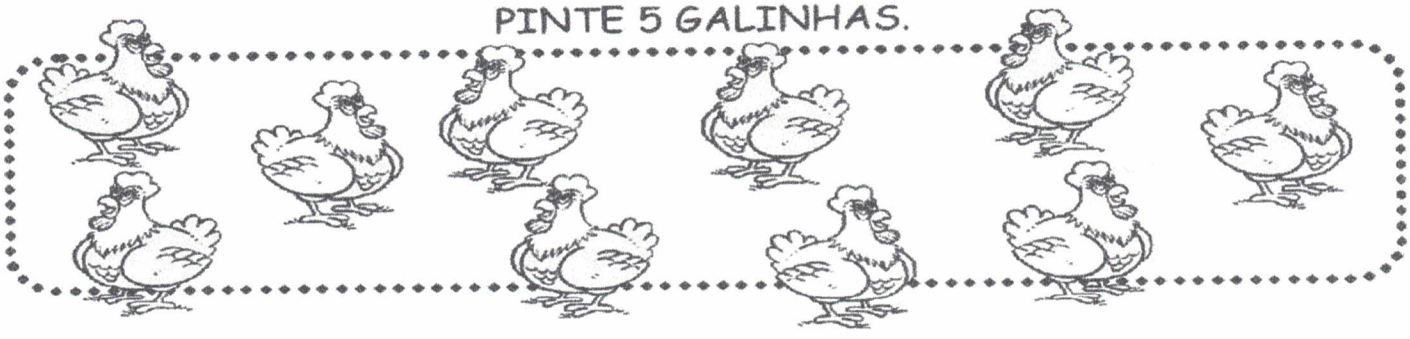

VAMOS TREINAR!

5	5	5	5	5	5	5	5	5
5								

PINTE 5 GALINHAS.

NOME:

DATA:_____/_____/2020

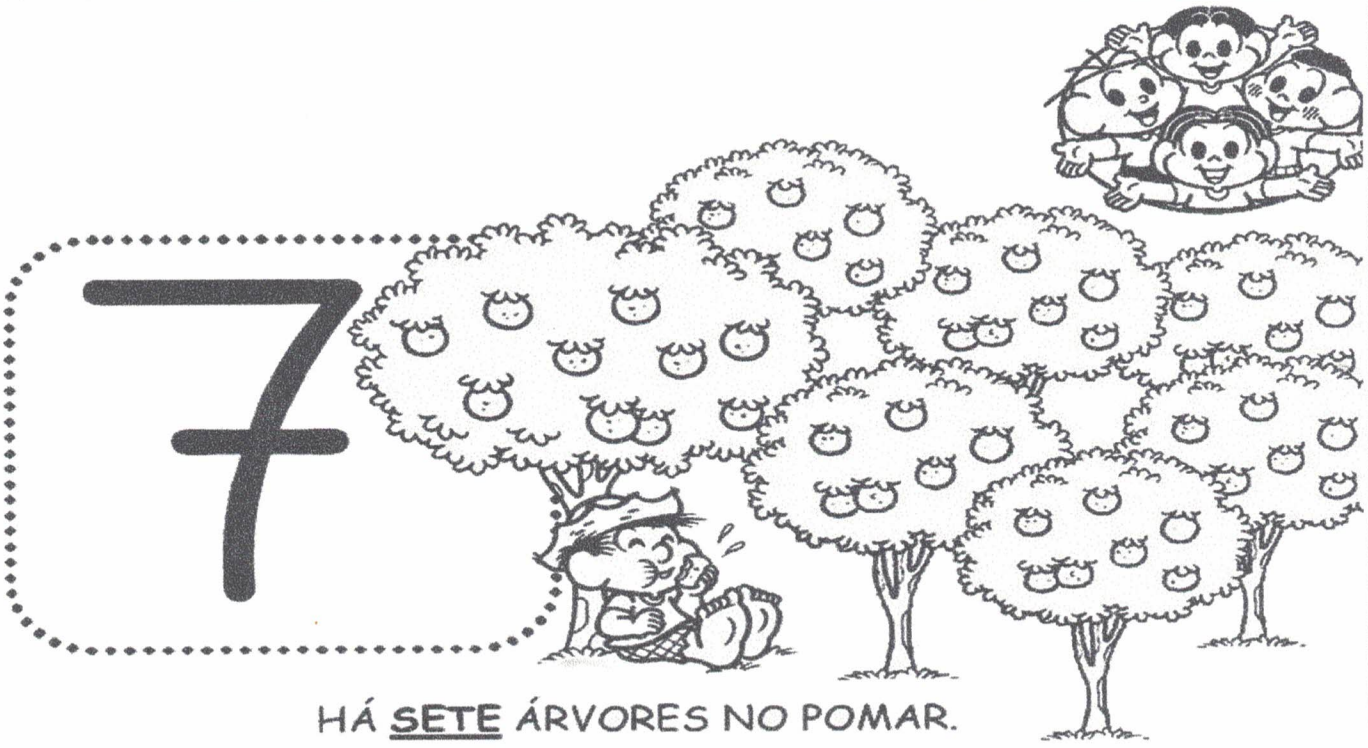

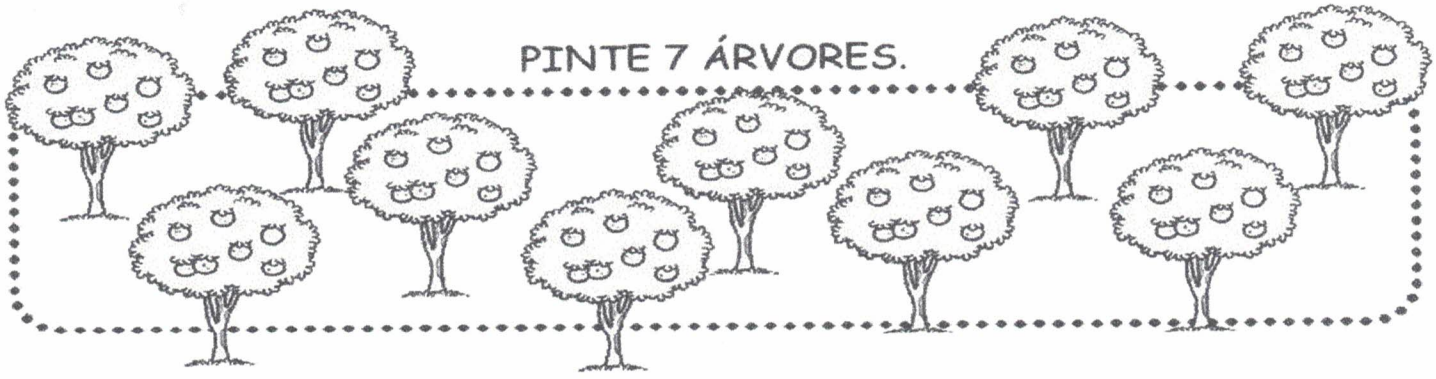

HÁ **SETE** ÁRVORES NO POMAR.

PINTE OS QUADRINHOS QUE TÊM O NÚMERO 7 ESCRITO CORRETAMENTE:

7	7	7	7	7	7	7	7	7

VAMOS TREINAR!

7	7	7	7	7	7	7	7	7
7								

PINTE 7 ÁRVORES.

NOME:

DATA:_____/_____/2020

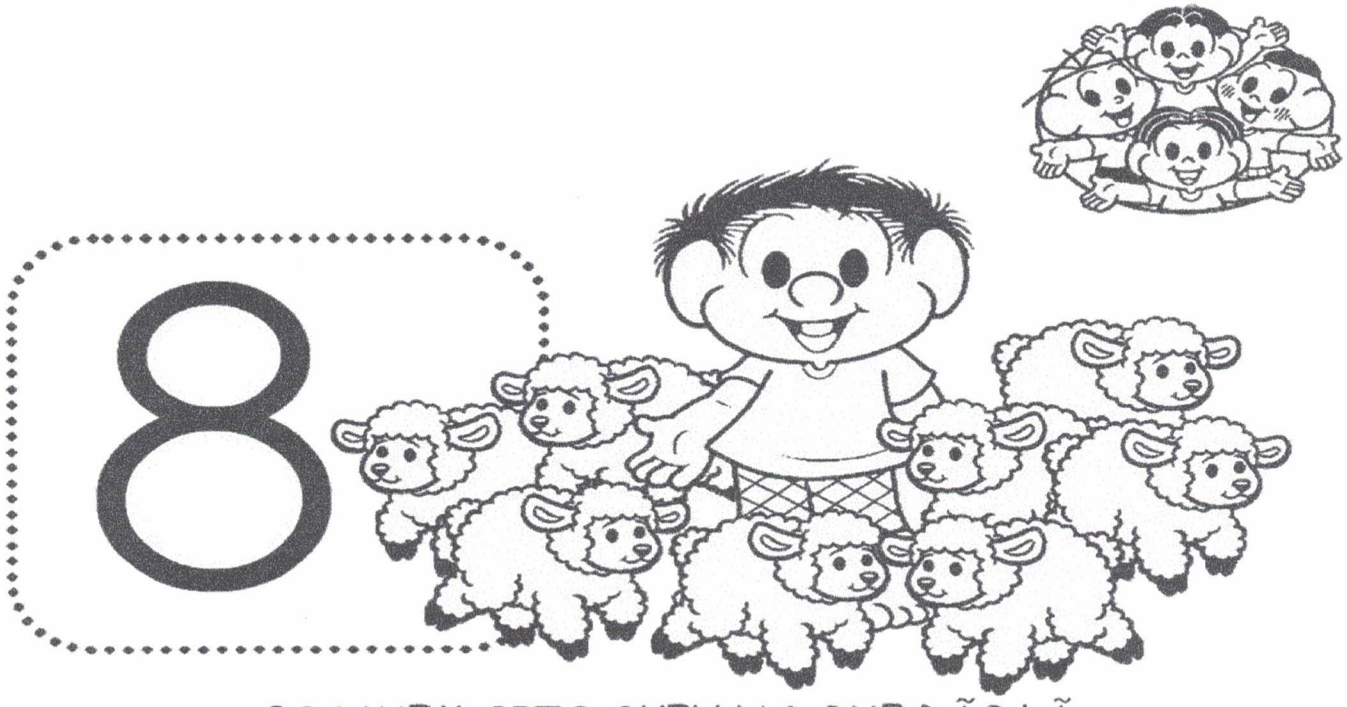

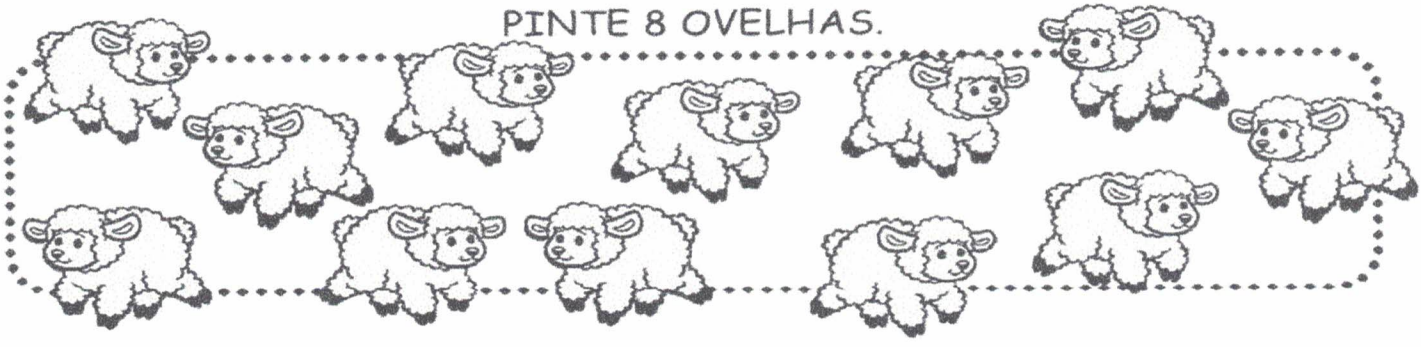

POSSUEM **OITO** OVELHAS QUE DÃO LÃ.

PINTE OS QUADRINHOS QUE TÊM O NÚMERO **8** ESCRITO CORRETAMENTE:

8	8	8	8	8	8	8	8	8

VAMOS TREINAR!

8	8	8	8	8	8	8	8	8
8								

PINTE 8 OVELHAS.

NOME:

DATA:_____/_____/2020

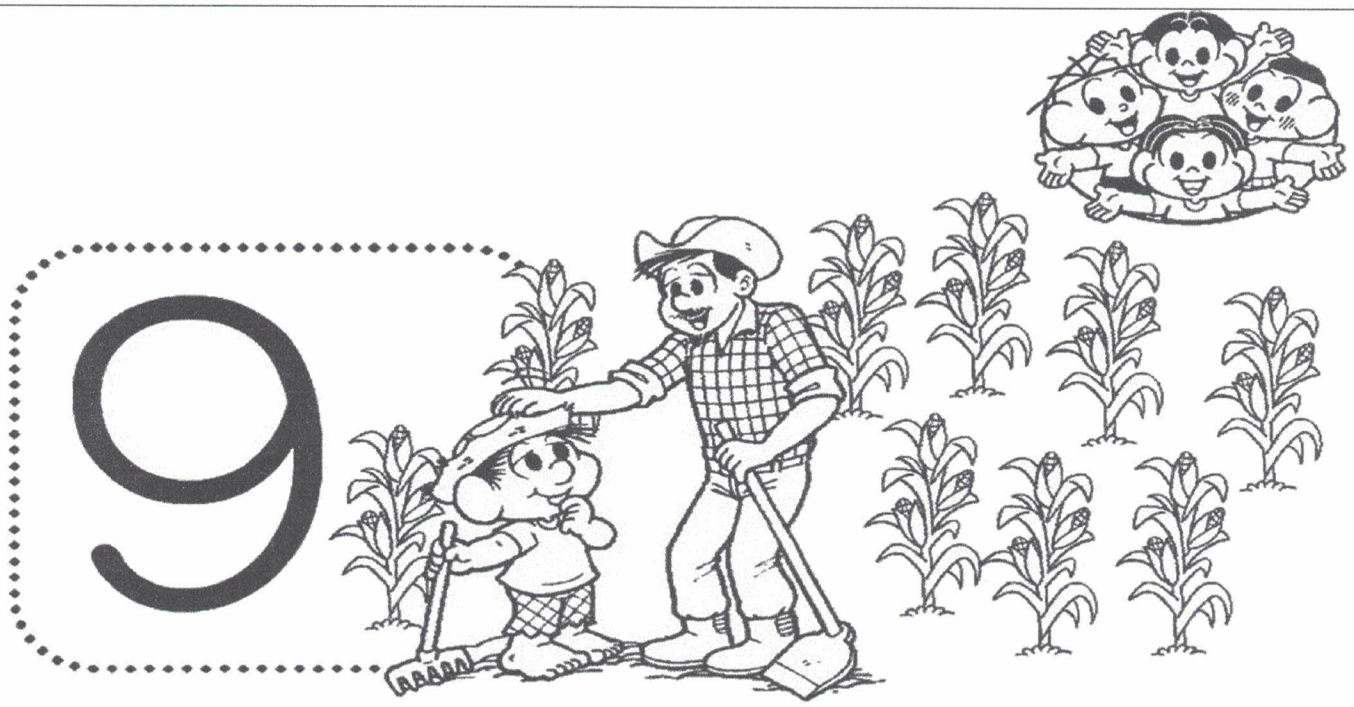

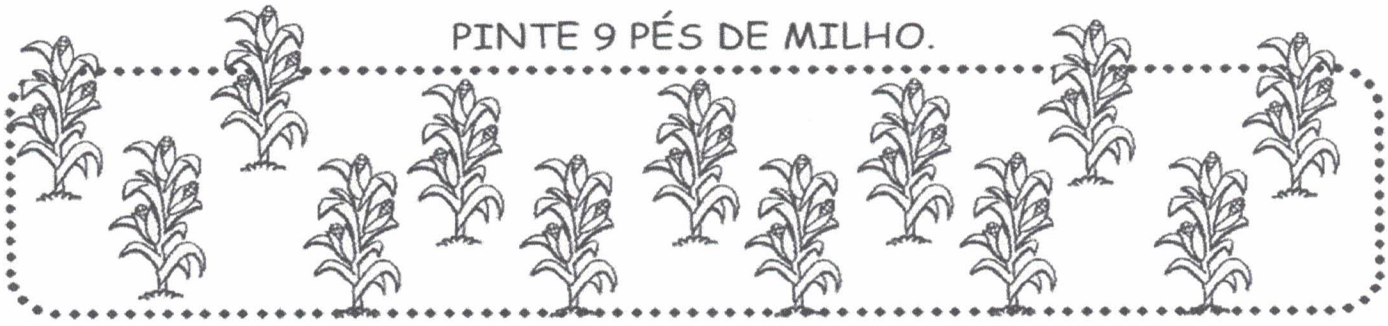

TÊM **NOVE** PÉS DE MILHO PLANTADOS.

PINTE OS QUADRINHOS QUE TÊM O NÚMERO **9** ESCRITO CORRETAMENTE:

9	9	9	e	9	9	e	9	9

VAMOS TREINAR!

9	9	9	9	9	9	9	9	9
9								

PINTE 9 PÉS DE MILHO.

NOME:

DATA:_____/_____/2020

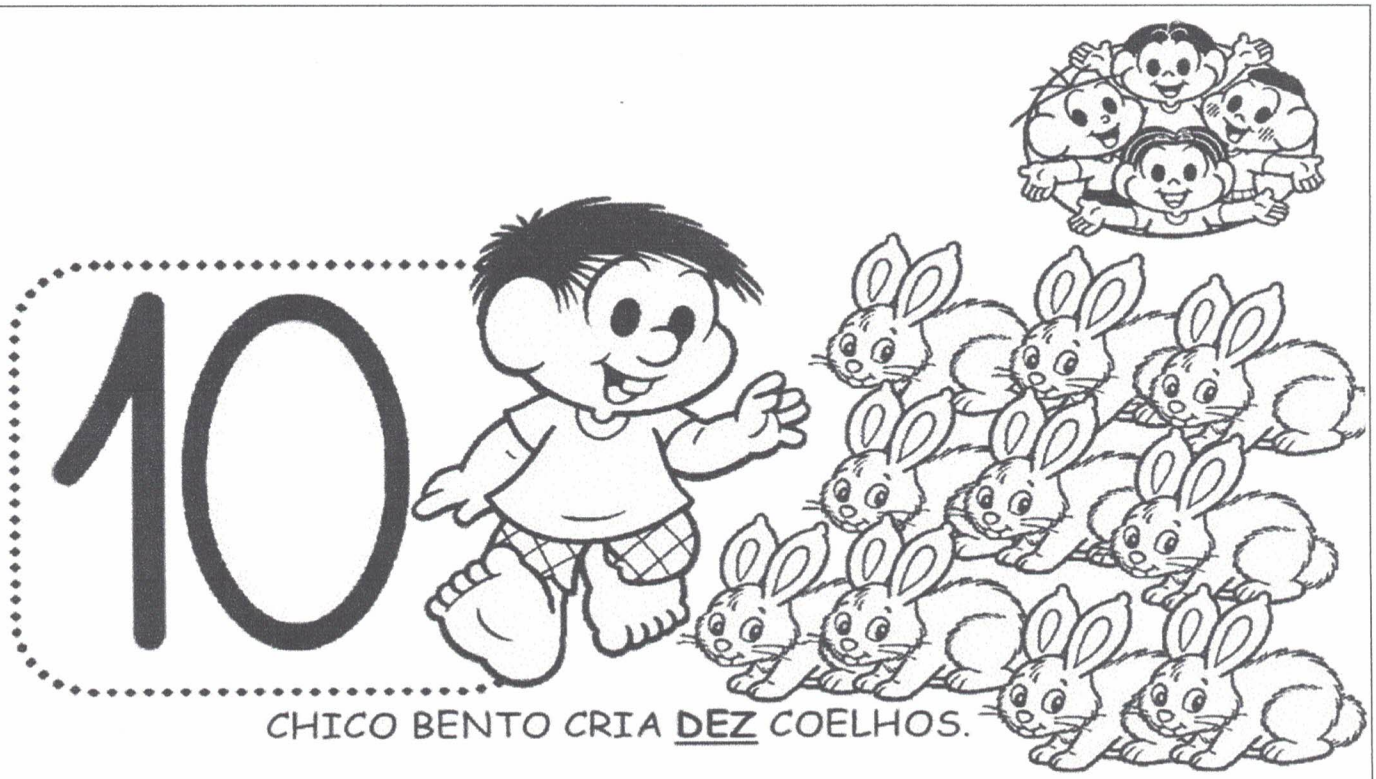

CHICO BENTO CRIA **DEZ** COELHOS.

PINTE OS QUADRINHOS QUE TÊM O NÚMERO **10** ESCRITO CORRETAMENTE:

10	01	10	10	10	10	01

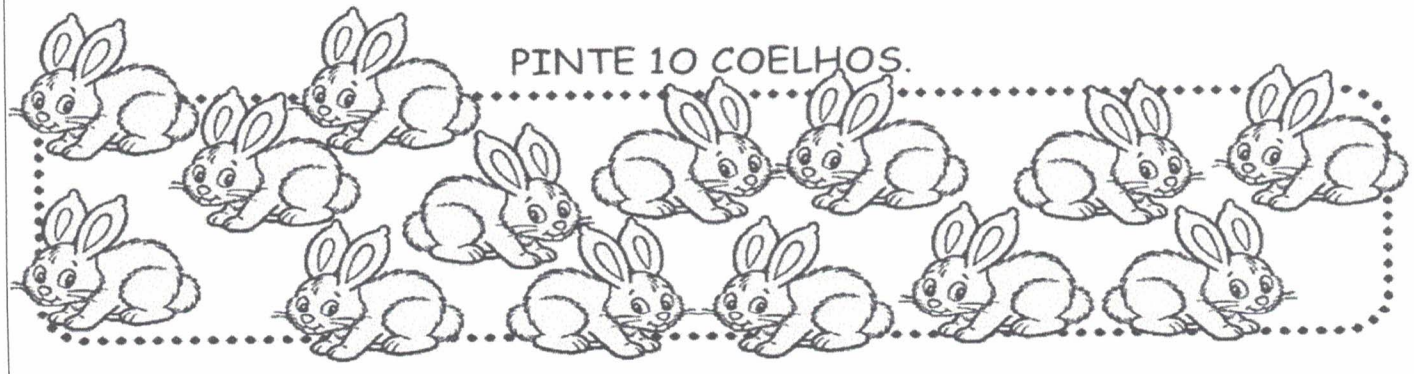

VAMOS TREINAR!

10	10	10	10	10	10	10
10						

PINTE 10 COELHOS.

NOME:

DATA:_____/_____/2020

PINTE O NÚMERO E COLE A QUANTIDADE CORRESPONDENTE:

1

2

3

NOME:

DATA:_____/_____/2020

PINTE O NÚMERO E COLE A QUANTIDADE CORRESPONDENTE:

4

5

6

NOME:

NOME:_____/_____/2020

PINTE O NÚMERO E COLE A QUANTIDADE CORRESPONDENTE:

7

8

9

NOME:

DATA:_____/_____/2020

PINTE O NÚMERO E COLE A QUANTIDADE CORRESPONDENTE:

10

NOME:

DATA:_____/_____/2020